Instructions: Study unit 1 of Cambridge Primary Science 3 and answer the following worksheets.

Worksheet 1.1a

Plant hunt

Name: _____ Date: _____

What plants can you find outside the classroom?

Label the stem, leaves and flowers then draw how the roots might look.

Example	Small plant
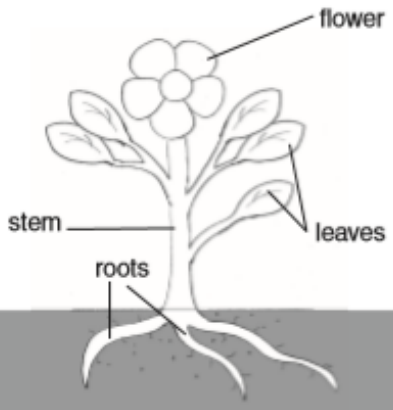	
Large plant	**Another plant**

Worksheet 1.1b

Plant parts

Name: _____ Date: _____

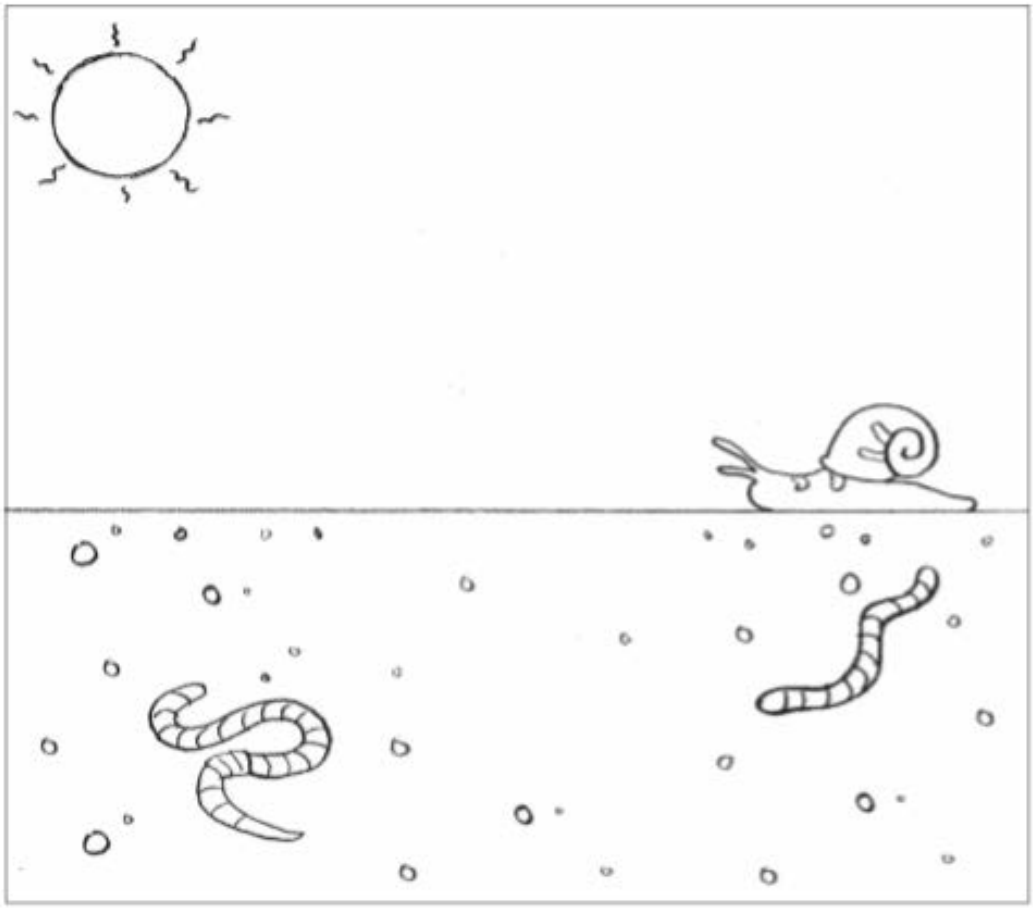

Draw a plant and label it.

Use these words:

roots	**stem**	**leaves**	**flower**

Worksheet 1.2c

Plants need light and water

Name: _____ Date: _____

Draw what will happen to these young plants.

Conditions	What will happen?
1 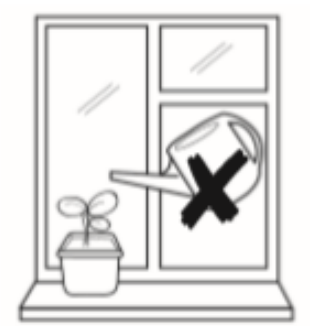	
2 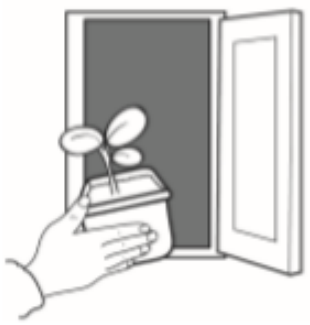	
3 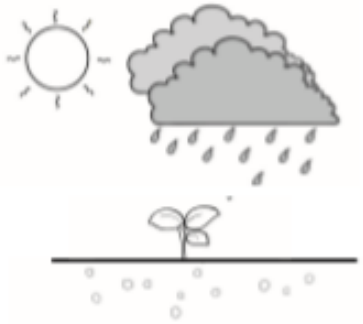	

Worksheet 1.4b

How many plants?

Name: _____ Date: _____

How many plants grow in these places?

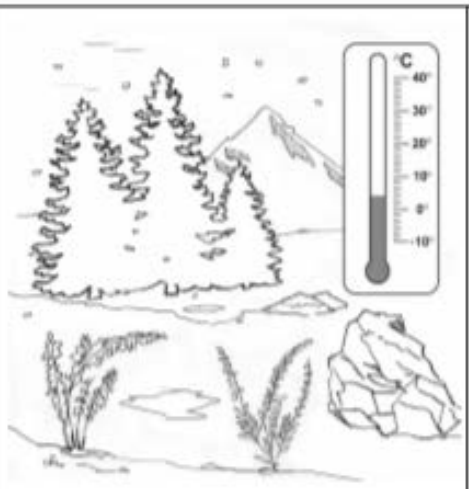	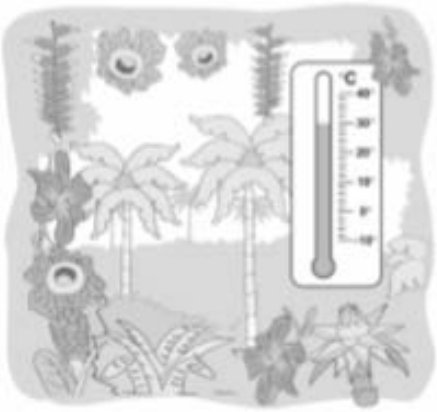
Mountain **Number of plants =**	**Jungle** **Number of plants =**
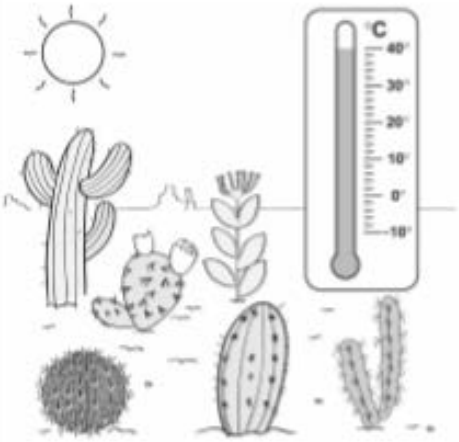	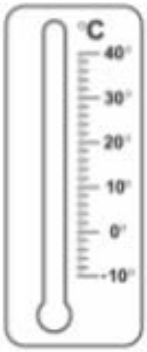
Desert **Number of plants =**	**Your own environment** **Number of plants =**

Seeds

Name: _____ Date: _____

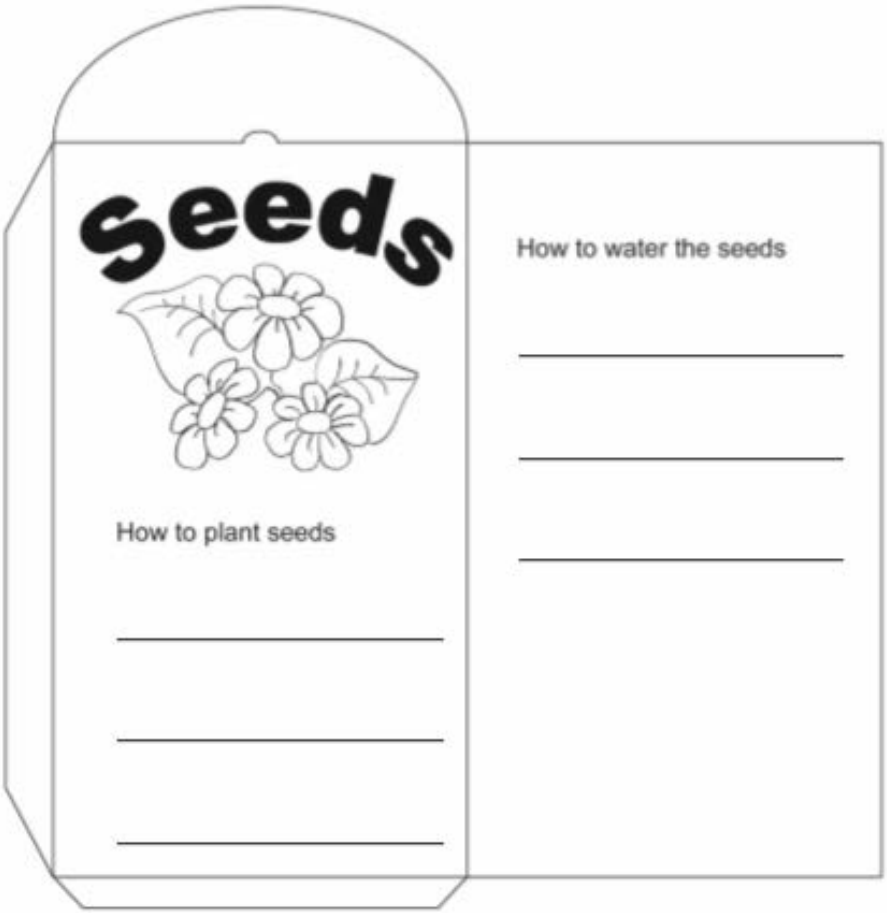

Write how to look after the seeds on this packet.